Name_____ Date_____

Ms. Adler/Ms. Malina Geometry

Summer Assignment for Students Entering Geometry

Directions:

- **Complete this assignment WITHOUT the use of a calculator.**
- **All work must be shown to receive credit.**
- **Write answers in the space provided.**
- **Complete this assignment before the first day of class and be ready to hand it in, fully complete, on the first day of class.**

Note to the Student:

The purpose of this assignment is to review topics that are essential to your success in Geometry. It will be assumed that all of the topics covered in this assignment, and in your previous math courses, have been mastered and will not need explanation as we use them in the Geometry course.

Please make sure that you complete this assignment no earlier than a month before school starts. You want to make sure to give yourself time to identify and relearn concepts you have difficulty with but you don't want to do it too early in the summer that you forget the material.

This assignment will have some weight in your first quarter grade, to be determined by the teacher of your class.

We hope you have a great summer and look forward to seeing you in the fall!

The Birch Math Department.

Solve each of the equations below.

1) $7x = -35$

Answer_____

2) $60 = 6x + 12$

Answer_____

3) $\frac{4}{5}x = -20$

Answer_____

4) $5 = -\frac{x}{3}$

Answer_____

5) $\frac{2x-5}{3} = \frac{x+7}{2}$

Answer_____

6) $12 = 3x - 9$

Answer_____

7) $x + 9x = 5$

Answer_____

8) $4x + 23 = 9x - 7$

Answer_____

9) $(4x+5)+(5x+40)=180$

Answer_____

10) $2(4x+4)=x+1$

Answer_____

11) $3(180-x)=2(90-x)$

Answer_____

12) $6(x-2)-2(x-7)=29$

Answer_____

Simplify the following:

13) $\sqrt{81}$

Answer_____

14) $\sqrt{36+64}$

Answer_____

15) $\sqrt{36}+\sqrt{64}$

Answer_____

16) $9\sqrt{40}$

Answer_____

17) $\sqrt{300}$

Answer_____

18) $\sqrt{13^3}$

Answer_____

19) $\left(\sqrt{21}\right)^2$

Answer_____

20) $5\sqrt{13}$

Answer_____

21) $\left(2\sqrt{3}\right)^2$

Answer_____

22) $\dfrac{24}{\sqrt{3}}$

Answer_____

23) $\dfrac{\sqrt{28}}{\sqrt{5}}$

Answer_____

24) $\left(5\sqrt{6}\right)\left(4\sqrt{2}\right)$

Answer_____

25) $12\sqrt{48}-2\sqrt{27}$

Answer_____

26) $5\sqrt{50}+6\sqrt{125}+7\sqrt{98}-3\sqrt{20}$

Answer_____

Simplify the following:

26) $\left(\dfrac{12}{35}\right)\left(\dfrac{22}{44}\right)$

Answer_____

27) $\left(4\tfrac{2}{3}\right)+\left(2\tfrac{3}{16}\right)$

Answer_____

28) $\dfrac{13}{15}+\dfrac{11}{30}$

Answer_____

29) $\left(\dfrac{13}{2}\right)^2$

Answer_____

30) $\dfrac{5xy}{10x^2}$

Answer_____

31) $\dfrac{9x-6y}{3}$

Answer_____

Evaluate each of the following for the indicated values of the variables. Express your final answers in simplest form.

32) $\frac{x+5}{y-2}$ for $x=-2$ and $y=-4$

33) $\frac{1}{3}x^2h$ for $x=4\sqrt{3}$ and $h=6$

Answer_____

Answer_____

34) $\sqrt{(x-5)^2+(y-3)^2}$ for $x=1$ and $y=0$

Answer_____

Solve each of the following equations for the stated value using the given information.

35) $A=\frac{1}{2}bh$. Find A when $b=4$ and $h=20$.

Answer_____

36) $a^2 + b^2 = c^2$**.** Find c when $a = 15$ and $b = 20$.

Answer_____

37) $A = \frac{1}{2}h(a+b)$**.** Find A when $h = 3, a = 3\sqrt{2}$, and $b = 7\sqrt{2}$.

Answer_____

Graph each of the following lines. State or label the *x* and *y* intercepts.

38)

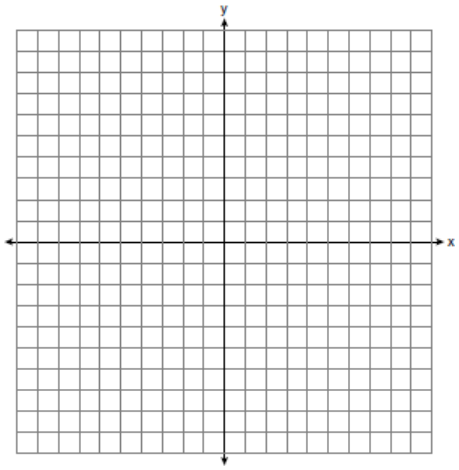

$y = 2x + 3$

39)

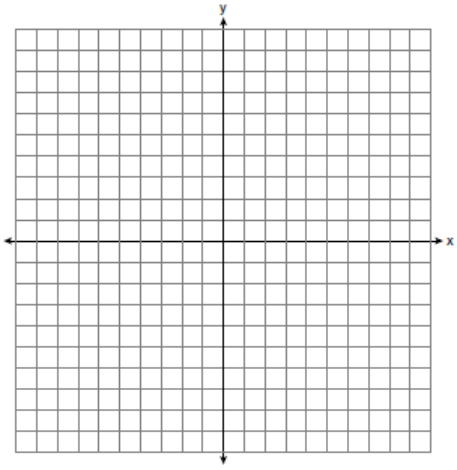

$y = \frac{3}{5}x - 10$

40)

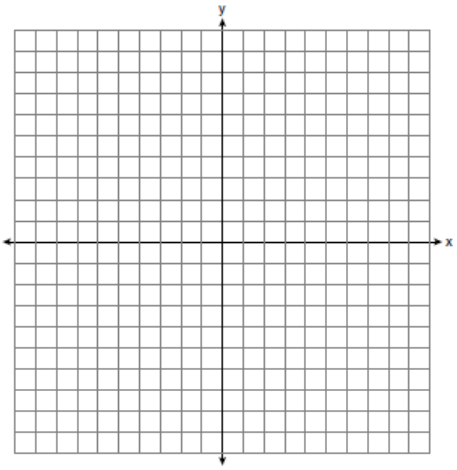

$2x + 3y = 12$

41)

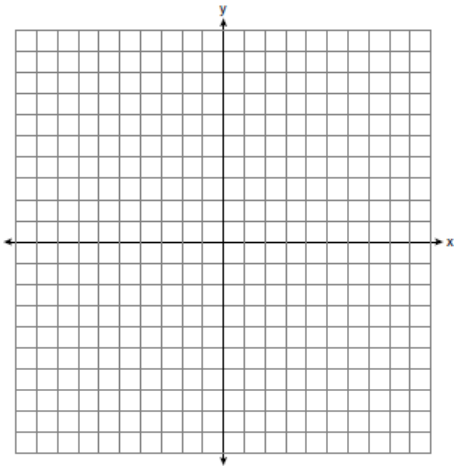

$y = 3$

Write an equation of the line described in each of the following problems.

42) The line going through the points $(-1,-8)$ and $(-7,20)$.

Answer_____

43) The line that passes through the point $(3,9)$ and is parallel to the line $y = 5x - 15$

Answer_____

44) The line that passes through the point $(6,10)$ and is perpendicular to the line $y + 2x = 8$.

Answer_____

Solve each system of equations.

45) $\begin{aligned} y &= 2x + 5 \\ 3x - y &= 4 \end{aligned}$

Answer_____

46) $\begin{aligned} x &= 8 + 3y \\ 2x - 5y &= 8 \end{aligned}$

Answer_____

47) $\begin{aligned} 3x + y &= 19 \\ 2x - 5y &= -10 \end{aligned}$

Answer_____

48) $\begin{aligned} 2x + 3y &= 4 \\ 5x + 4y &= 3 \end{aligned}$

Answer_____